LOHANA SCHOOLS

P.4 ENGLISH REVISION WORK: 2020

ACTIVITY THREE.

Re-write as instructed in the brackets.

1. Namukwaya is a kind girl. Nambi is also a kind girl. (Begin: Both….and….)
2. Aunt Alice carried the baby. (Begin: The baby was….)
3. That is the woman. Her husband died on Christmas day. (Use:…..whose….)
4. Martha likes apples more than mangoes. (Use:…prefers…..)
5. I gave you my pencil last week. I need my pencil. (Use….which….)
6. I will get some money. I will buy a doll. (Begin: If I get…..)
7. An elephant is a large animal. (end:….animals)
8. He went to the market. He bought some food. (Use:…and….)
9. I saw some money in your bag. (Use:…any….)
10. One man's meat…..(complete correctly)

11. A Re-arrange the sentences below correctly to make a meaningful story.

i. The other one is Kampiina Zuliaka.
ii. I am in Primary Four this year.
iii. My name is Zibondo Ismail.
iv. One is Patel Kumar.
v. I have two best friends in my class.

Form and write five correct sentences from the table below.

The cows		Near the fuel station
The pupils		Opposite the supermarket
The bank	Is	Walking along the road.
Our school		Playing behind the classroom
The pedestrians	are	Grazing beside the lake shoes.
The butcher's		Along Katumba Road.

<u>Fill in the gaps with suitable words to complete the sentences.</u>

12. There isn't _____ tea left in the flask.

13. We come to school _____ van.

14. The road _____ goes to the market is muddy.

15. Jonah prefers cakes _____ biscuits.

16._____ I use your pencil, please?

P.4 SCIENCE REVISION WORK ACTIVITY THREE: 2020

1. Give one use of leaves to people.
2. Draw a simple serrated leaf.
3.

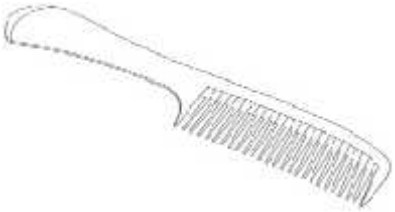

Which part of a leaf is used for breathing?
5. Give one example of a plant with a network venation.
6. What is photosynthesis?
7, Mention one way in which leaves are important to plants.
8. How do we call the green payment in plants?
9. What are germs?
10.Write down one importance of sanitation.

Use the diagram below to answer question 3.

11. How is such an equipment helpful in maintaining personal hygiene?
12. How is personal hygiene different from sanitation?
13. Which clouds provide us with rain?
14. Identify the part of the fish used for smelling and tasting.
15. State one reason to why animals make sounds.
16. Name any one immunisable disease you know.
17. Give one raw material needed during photosynthesis.
18. What is transpiration?
19. How is chlorophyll important during photosynthesis?
20. Why can't plants make their own food at night?
21. How is the process of photosynthesis important to animals?
22. Give any one condition needed for photosynthesis apart from chlorophyll.
23. Mention any one importance of transpiration in the environment.
24. Give any one example of a plant with a climbing stem.

P.4 MATHS REVISION WORK ACTIVITY THREE: 2020

1. Subtract 12 from 33.
2. Write 102,300 in word.
3.

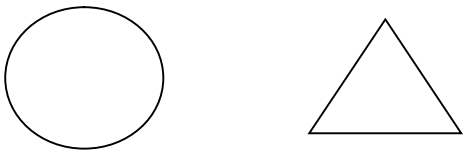

Name the shapes below.

4. Find the missing number $\square$ - 5 = 5.
5. List odd numbers less than 11.
6. The cost of one book is sh,1500. Find the cost of 2 books.
7.

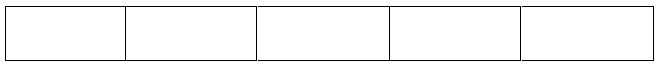

Shade $\frac{2}{5}$ of this diagram

8. A boy is 10 years old, The sister is 8 years old. Find the difference of their ages.

9. Expand using values 7,483

10. Round off 827 to the nearest tens.

11.

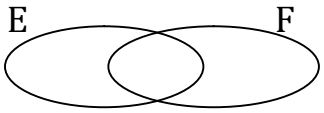

Use the Venn diagram and shade. E U F.

12.Compare set A and set B using Equivalent or non equivalent.

A={ball, book, box} B= {chair, table, bench}

1.

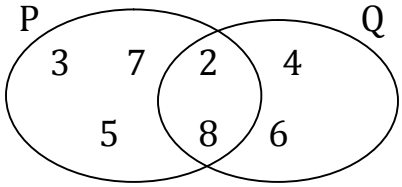

List the members of set P union Q

2.

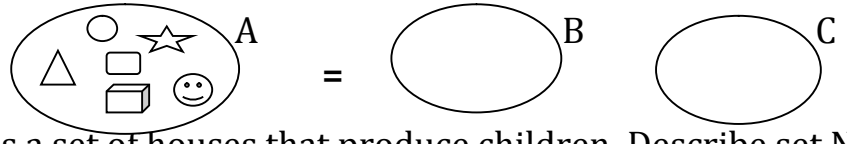

Form two new sets B and C from set A.

3. Set N is a set of houses that produce children. Describe set N.
4. Name the set of numbers in set K.
   K={0,2,4,6,8…}
5.

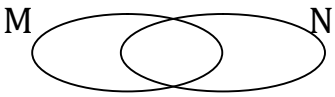

M={1,2,3,4,5} , N={2,4,6,8} . Show M and N on a Venn diagram

P.4 RELIGIOUS EDUCATION REVISION WORK ACTIVITY THREE: 2020

1. Either: Name the place where Adam lived?

   Or: Who is a Caliphs?
2. Either: Name the creature that tempted Eve?

   Or: Write down one reason why Adam was chased out of the Garden of Eden.
3. Both: Mention one group of people who mis-use their bodies.
4. Both: Mention any one consequence of sin.
5. Both: From what material did God create Adam?
6. Both: a)How was Eve/Hawa created?

   b)List and draw the 3 things that God created on the 4th day?
7. Either: a) Why was Adam and Eve sent out of the Garden of Eden?

   b) Write down any one punishment God gave to Eve.

   c) Mention the 2 sons of Adam and Eve.

   Or: a) Mention any 2 ways Prophet Muhammed showed that he loved his people.

   b) Why are the Caliphs important in Islam?
8. Either: What was the sign of the covenant between God and Noah?

   Or : Write down the book which was given to Prophet Musa.
9. Either: Why is Mount Ararat important to the story of Noah?

   Or: Mention the prophet who was given a message by Allah on Mt. Noor.
10. Either: Why was Cain the son of Adam considered to be a bad person?

    Or: Why was prophet Muhammad (P.B.U.H) tortured by Meccan pagans?
11. Either: Mention Abraham's first name.

    Or: Mention the wife of Prophet Ibrahim.
12. Either: Who was Abraham's promised son?

    Or: Name the son of Prophet Ibrahim.
13. Either: Give the meaning of the following names;

    a)Abraham b) Isaac c) Canaan d) Jacob

    Or: Name the five prayers said by Muslims in a day.
14. Either: Draw Noah's Ark and show two of the creatures that entered it.

    Or: Draw a crescent.
15. Either: a) Give the meaning of the word Gospel.

    b)Apart from Matthew, mention the three other gospel books.

    Or: a) Give the meaning of Salat.

    b) Apart from Aswir, mention three other daily prayers in Islam.

P.4 SOCIAL STUDIES REVISION WORK ACTIVITY THREE: 2020

1. What are lines of latitude?
2. Name the major line of latitude marked 0°.
3. Why is the Prime Meridian also known as the Greenwich Meridian?
4. State the general name for all lines of Latitude.
5. Which major line of Longitude is marked 0?
6. Mention the line of Longitude used to determine the international date and time.
7. a) Give two importance of lines of latitude and longitude to a map reader.
   b)State another name for lines of longitude
   c)Mention two districts in Uganda crossed by the Equator.
8. What name is given to the four major points of a compass?
9. State the role of a gatekeeper at school.
10. Why are shadows shorter during midday?
11. Give one reason why Kalangala and Buvuma are called island districts.
12. Which ministry is responsible for all the districts in Uganda?
13. State any one way how police keeps law and order.
14. a)Who heads Bank of Uganda by title?
    b) Mention one function of Bank of Uganda.
    c) How are commercial banks important to traders in our district?
    d) In which urban council is the central bank of Uganda found?
15. In which district is our school found?
16. Name Uganda's capital city.
17. How is a fence useful to a school?
18. In which urban council is the Uganda Museum located?
19. How are hills useful to builders?
20. How are pilots always able to find the right direction when flying aeroplanes?
21. a) In which urban council are the following important places found in Kampala?
    i. Mulago National Referral Hospital
    ii. ii) The Parliament of Uganda
    b) Which problem will be faced by community without a hospital?
    c) Which service is provided in hotels?