MOTHERCARE PREPARATORY SCHOOLS

ASSESSMENT ONE - 2021

P.1 MATHEMATICS

Name: _____ stream: _____

Branch: _____

1.	**Count and write the number.** 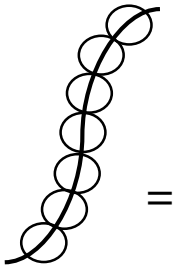 = _____ 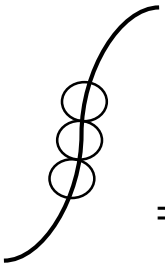 = _____
2.	**Add:** **T** **O** **T** **O** 3 2 metres 4 5 ⌀⌀⌀○○ +3 7 metres -2 3 _____ _____ _____ _____
3.	**Draw these sets.** a. 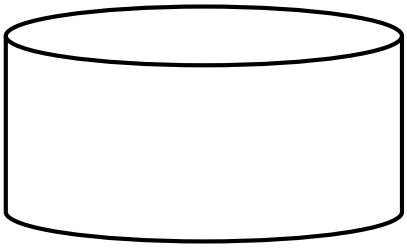 A set of 8 apples. b. 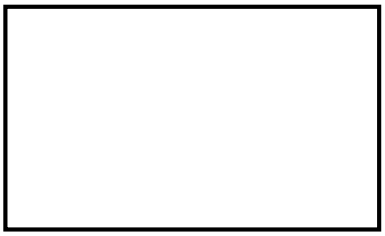 A set of 4 eggs. c. 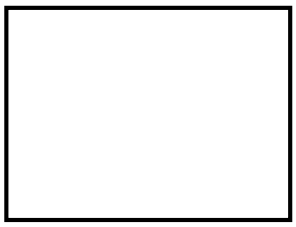 An empty set.

3.	**Identify and name the shapes.** 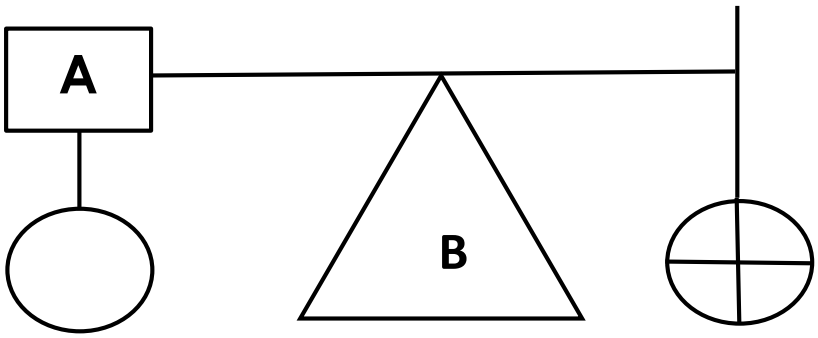 a = _____ b = _____
4.a	**Write these numbers starting from the biggest.** 14, 12, 18 _____
b.	**Arrange numbers from small to big.** 1, 10, 7, 9 = _____
5.	**Tell the time.** **a** 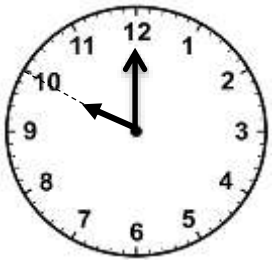 It is _____ o'clock. **b.** 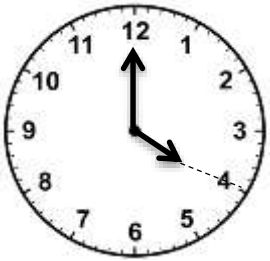 It is _____o'clock
6.	**Write the number names.** a. 9 _____ b. 12 _____
7.	**Compare the following using "taller" or "shorter".** 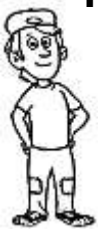 Okello 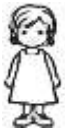 Ruth Ruth is _____ than Okello. Okello is _____ than Ruth.

8.	**Complete the abacus.** 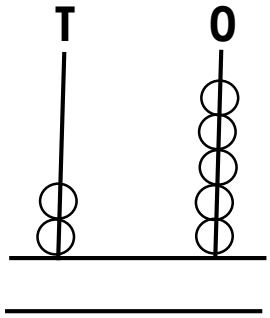 _____ 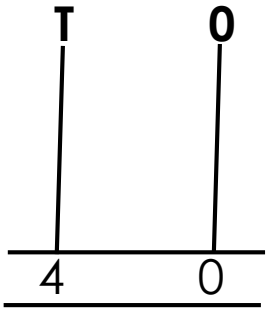
9.	**Group the eggs in twos.** 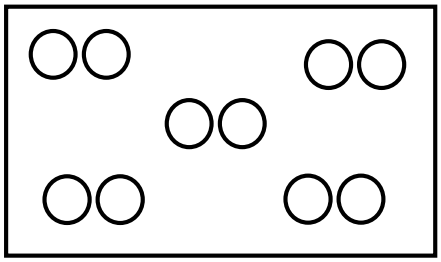 a. There are _____ groups of twos. b. How many eggs are there altogether? _____ eggs.
10.	**Multiply;** 2 X 3 = _____ 5 X 0 = _____
11.	**Match correctly.** 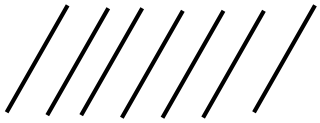 4 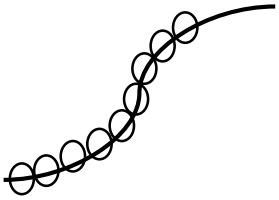 2 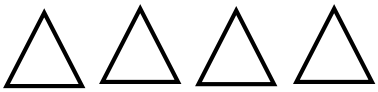 7 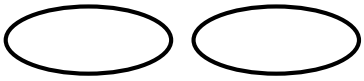 9

12.	**Write the missing letters.** Sund ____ y Fr ____ day
13.	**Fill in correctly.** 35 = 3 tens 5 ones. 24 = ____ tens ____ ones. 19 = ____ tens ____ ones. 7 = ____ tens ____ ones.
14.	**Use a numberline to workout:** a. 3 + 2 = _____ 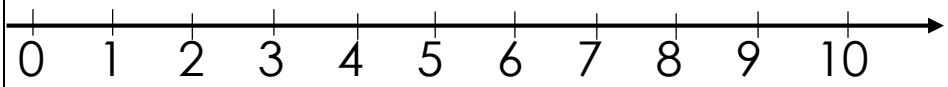 b. 5 - 3 = _____ 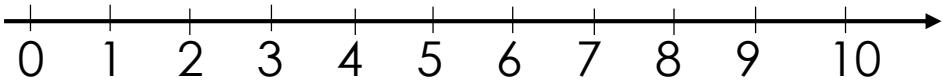
15.	**Join the sets below.** 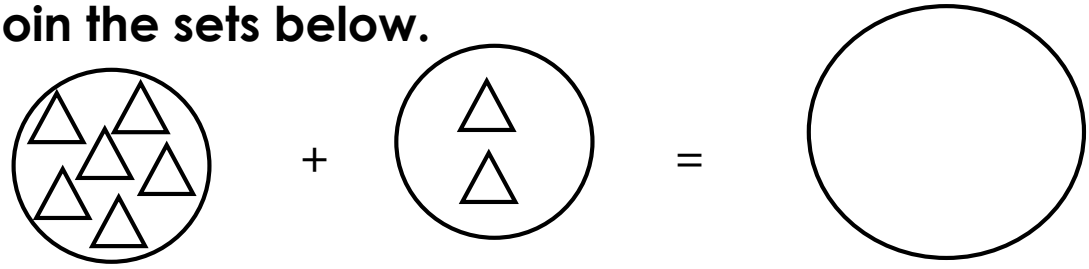 6 + 2 = _____ 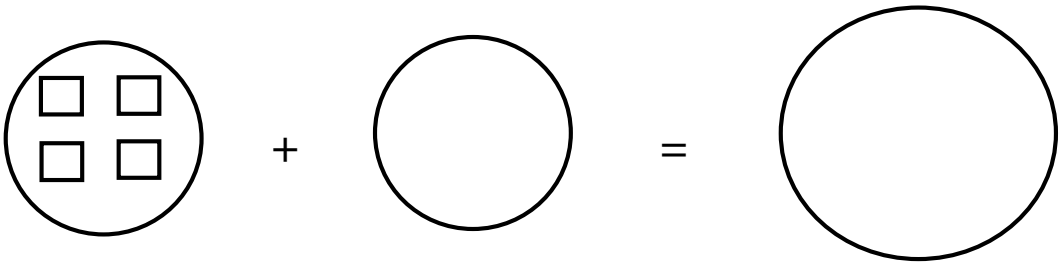 4 + 0 = _____

16.	**Answer correctly.** 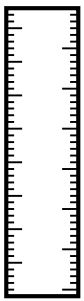 5 metres **Ruler A** 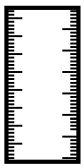 2 metres **Ruler B** a. Which ruler is longer? _____ b. Ruler _____ is shorter. c. Ruler A has _____ metres.
17.	**Fill in the missing numbers.** a. 6 + ☐ = 9 b. ☐ + 5 = 7
18.	**Circle the less number.** **(1mk@)** a. 10 and 20 b. 5 and 2
19.	**Add correctly;** a. 3 + 1 + 2 = _____ b. 2 + 3 + 5 = _____
20.	**Word problems.** There are _____ days in a week.
21.	How many letters are in the word "Sunday"? _____ letters.

22.	I have _____ fingers.
23.	Tom is 7 years old. Tina is 4 years old. How old is Tom and Tina altogether?
24.	**Write these numbers in figures.** **(1mk@)** a. fourteen _____ b. twenty five _____ c. eight _____
25.	Write a half in figures. **(1mk)** _____

-<u>The end</u>-